JUNIOR ASSESSMENT OF MATHEMATICS (JAM)
ASSESSMENT BOOKLET

MINISTRY OF EDUCATION
Te Tāhuhu o te Mātauranga

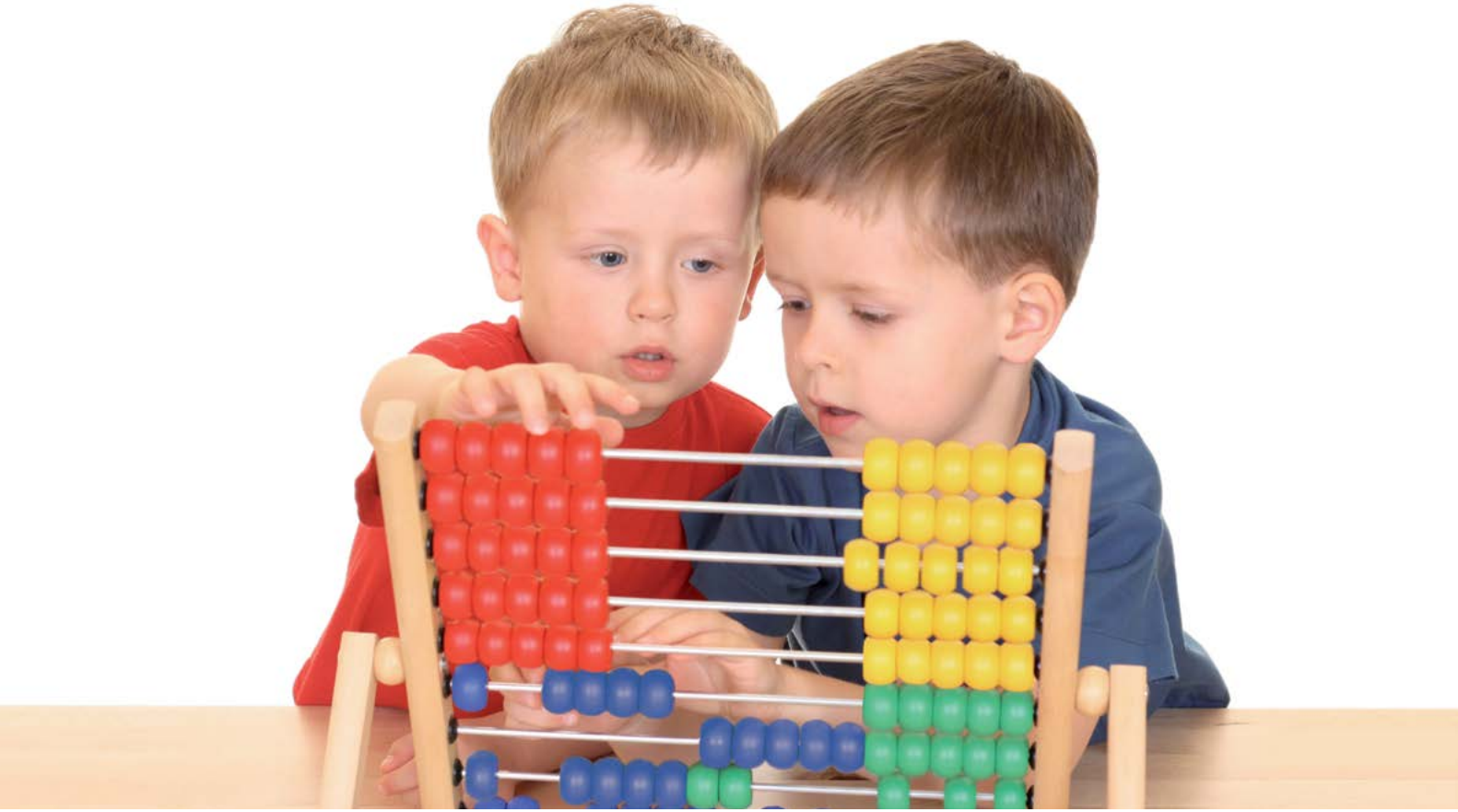

COPYRIGHT © NEW ZEALAND MINISTRY OF EDUCATION 2013

MINISTRY OF EDUCATION
Te Tāhuhu o te Mātauranga

8 + 7

14 – 5

COPYRIGHT © NEW ZEALAND MINISTRY OF EDUCATION 2011

There are 42 sheep in one paddock and 30 sheep in the other paddock. How many sheep are there altogether?

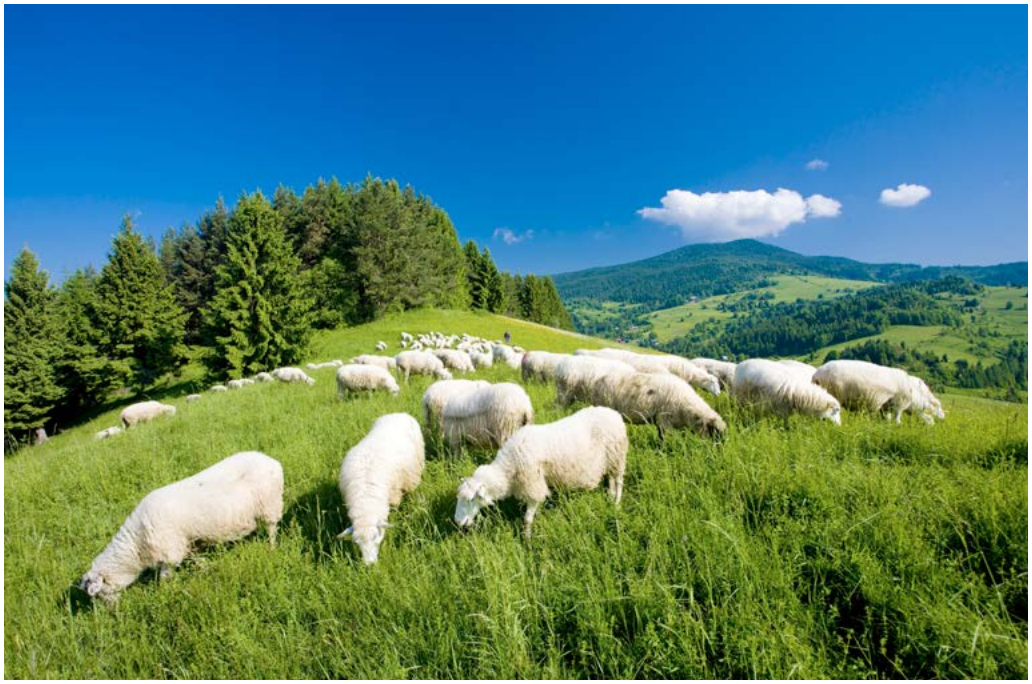

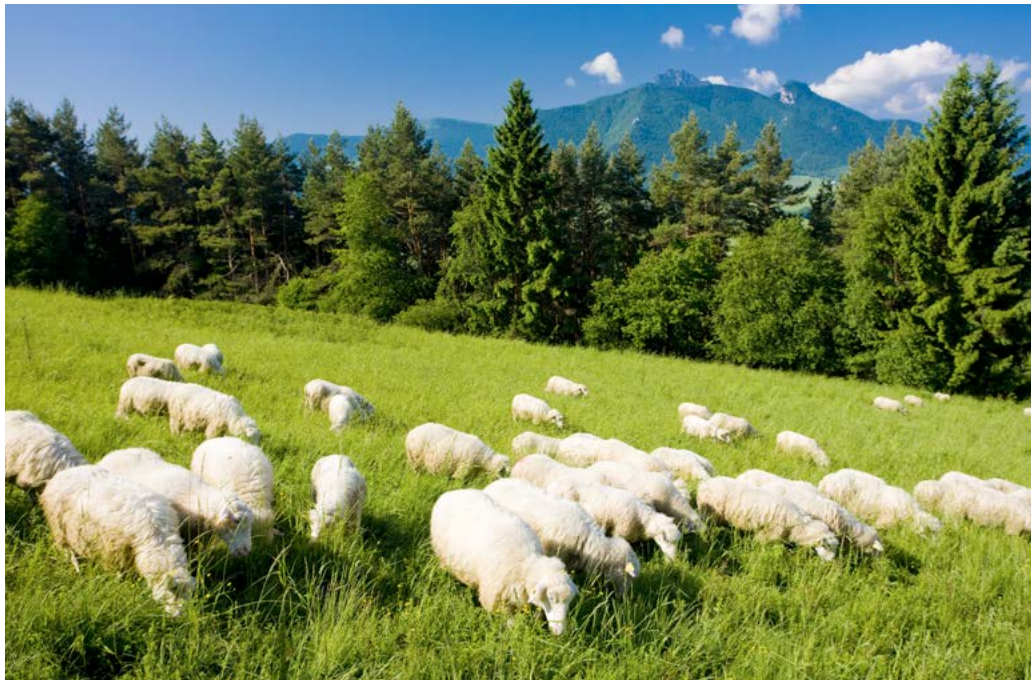

COPYRIGHT © NEW ZEALAND MINISTRY OF EDUCATION 2011

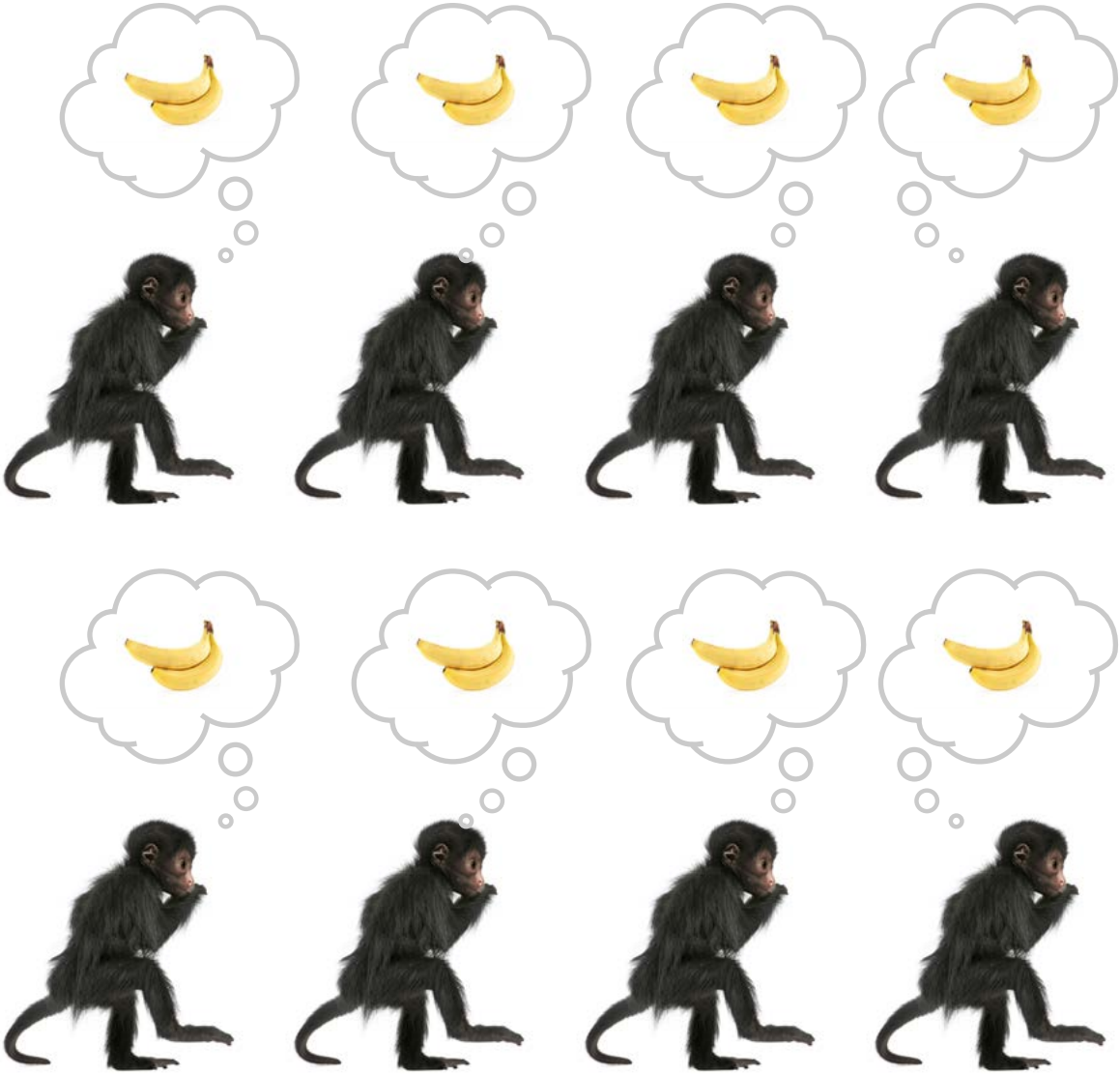

COPYRIGHT © NEW ZEALAND MINISTRY OF EDUCATION 2011

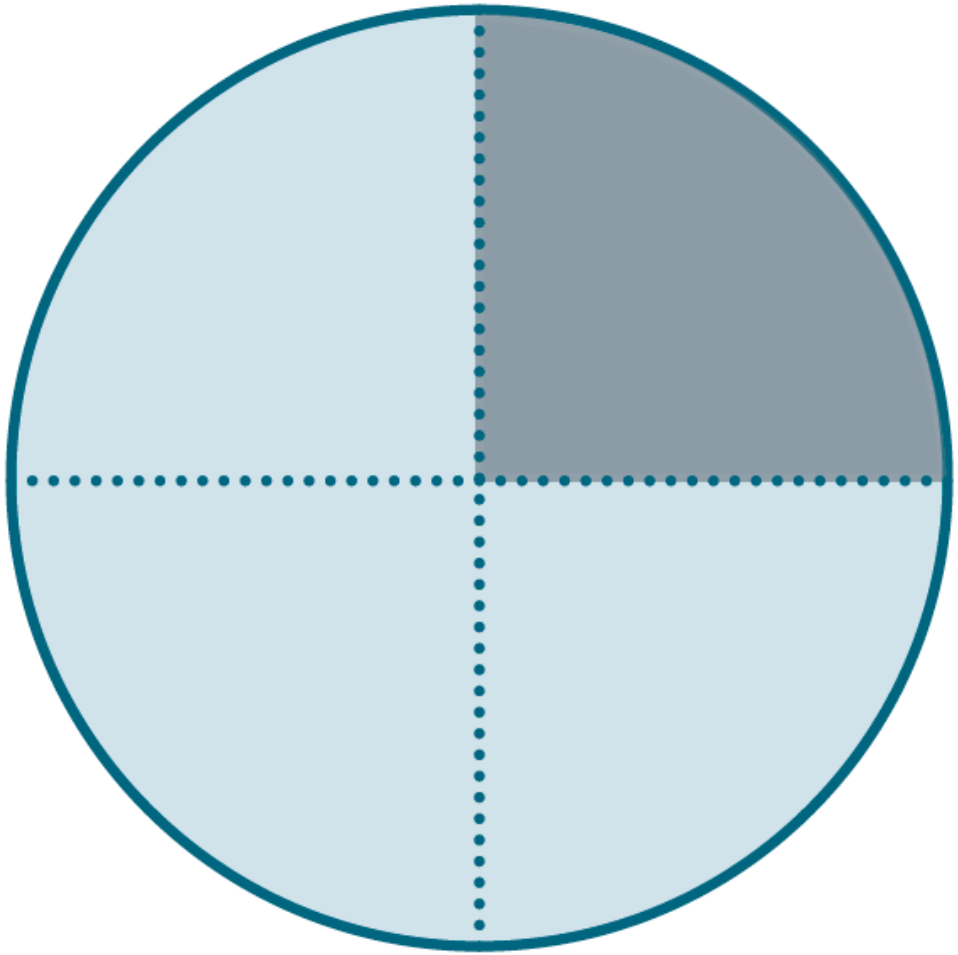

COPYRIGHT © NEW ZEALAND MINISTRY OF EDUCATION 2011

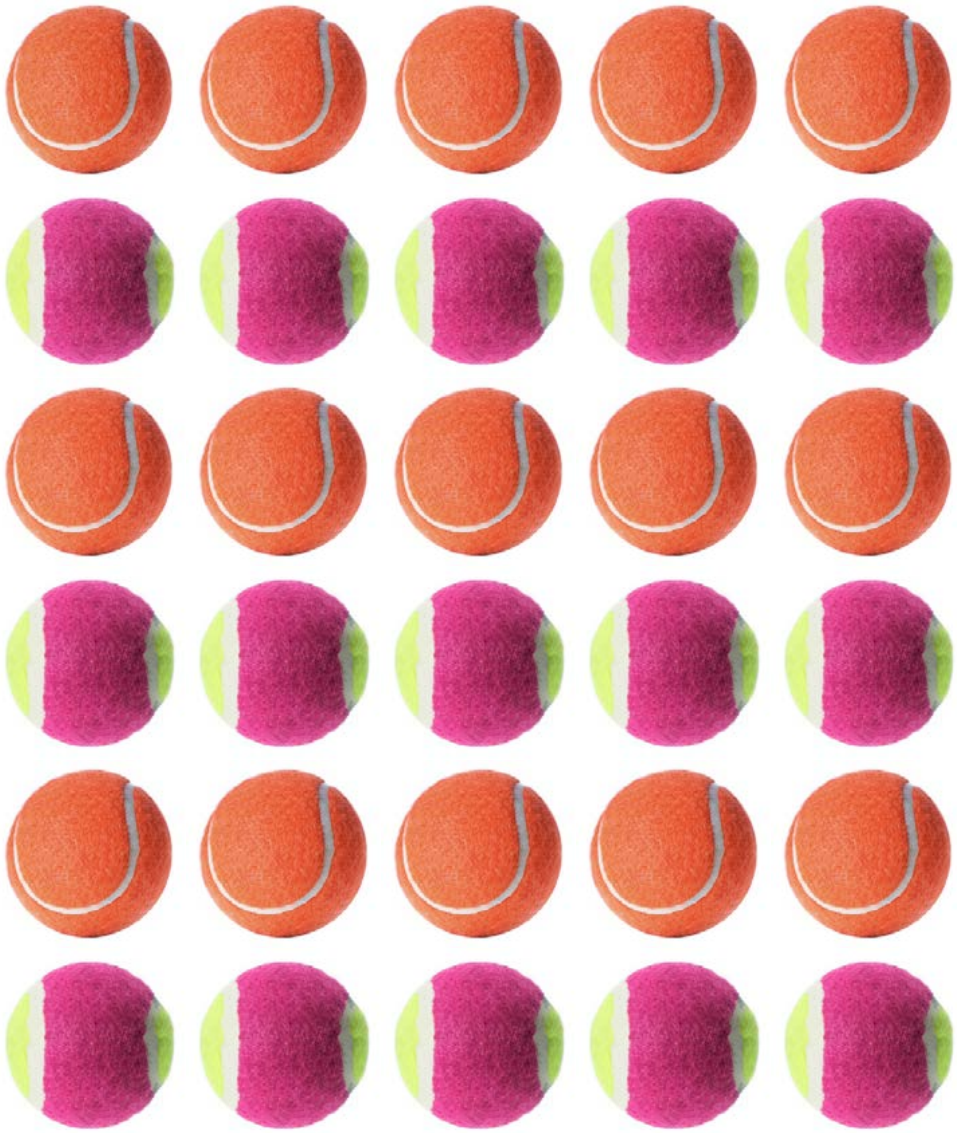

COPYRIGHT © NEW ZEALAND MINISTRY OF EDUCATION 2011

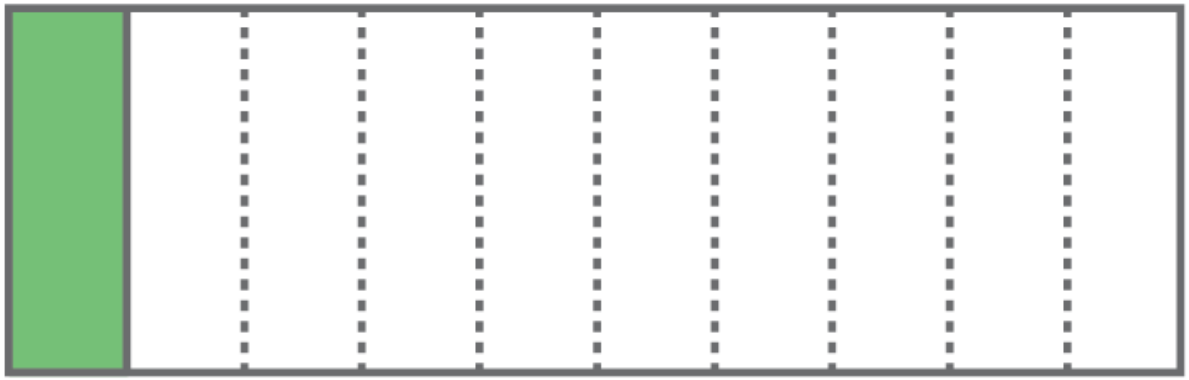

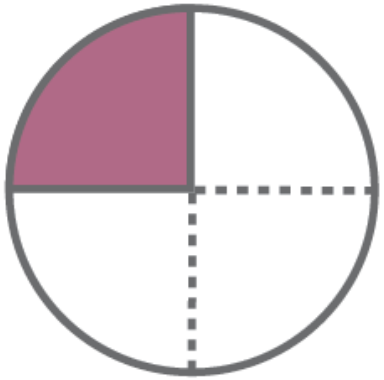

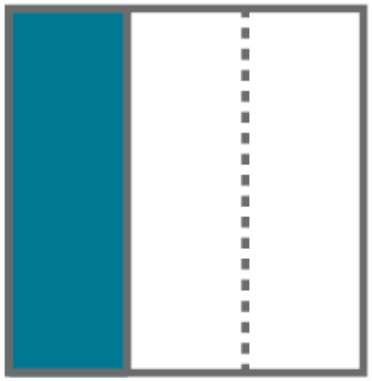

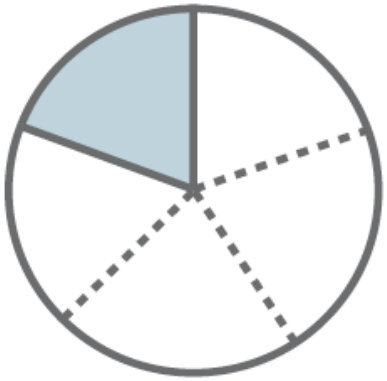

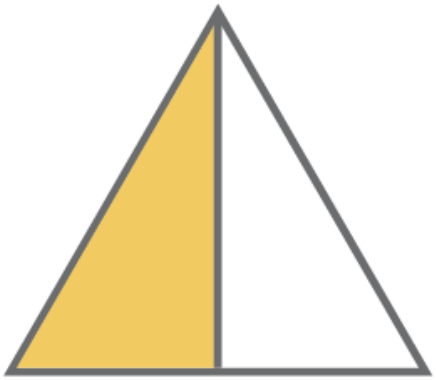

COPYRIGHT © NEW ZEALAND MINISTRY OF EDUCATION 2011

How many groups of 10 can you make with 70 sticks?

COPYRIGHT © NEW ZEALAND MINISTRY OF EDUCATION 2011

A DVD player costs $240. How many $10 notes do you need to pay for it?

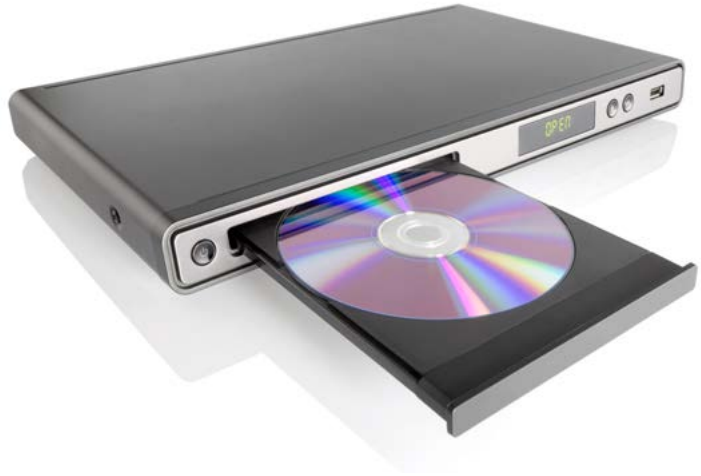

COPYRIGHT © NEW ZEALAND MINISTRY OF EDUCATION 2011

$2 + 3$

$1 + 4$

$5 + 4$

$5 - 2$

$3 + 3$

$7 + \square = 10$

$2 + 8$

$4 + 4$

COPYRIGHT © NEW ZEALAND MINISTRY OF EDUCATION 2011

$10 + 8$

$7 + 7$

$9 + 9$

$5 + 6$

$7 - 3$

$9 - 6$

$8 + 6$

$7 + 5$

COPYRIGHT © NEW ZEALAND MINISTRY OF EDUCATION 2011