Counting Counts

You need ☑ two empty tens frames
☑ counters ☑ a classmate

Activity

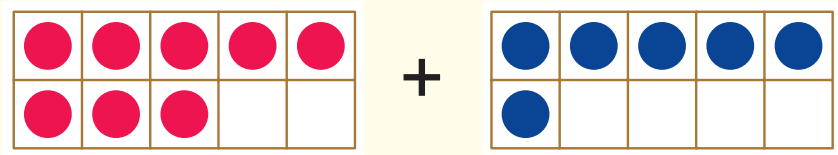

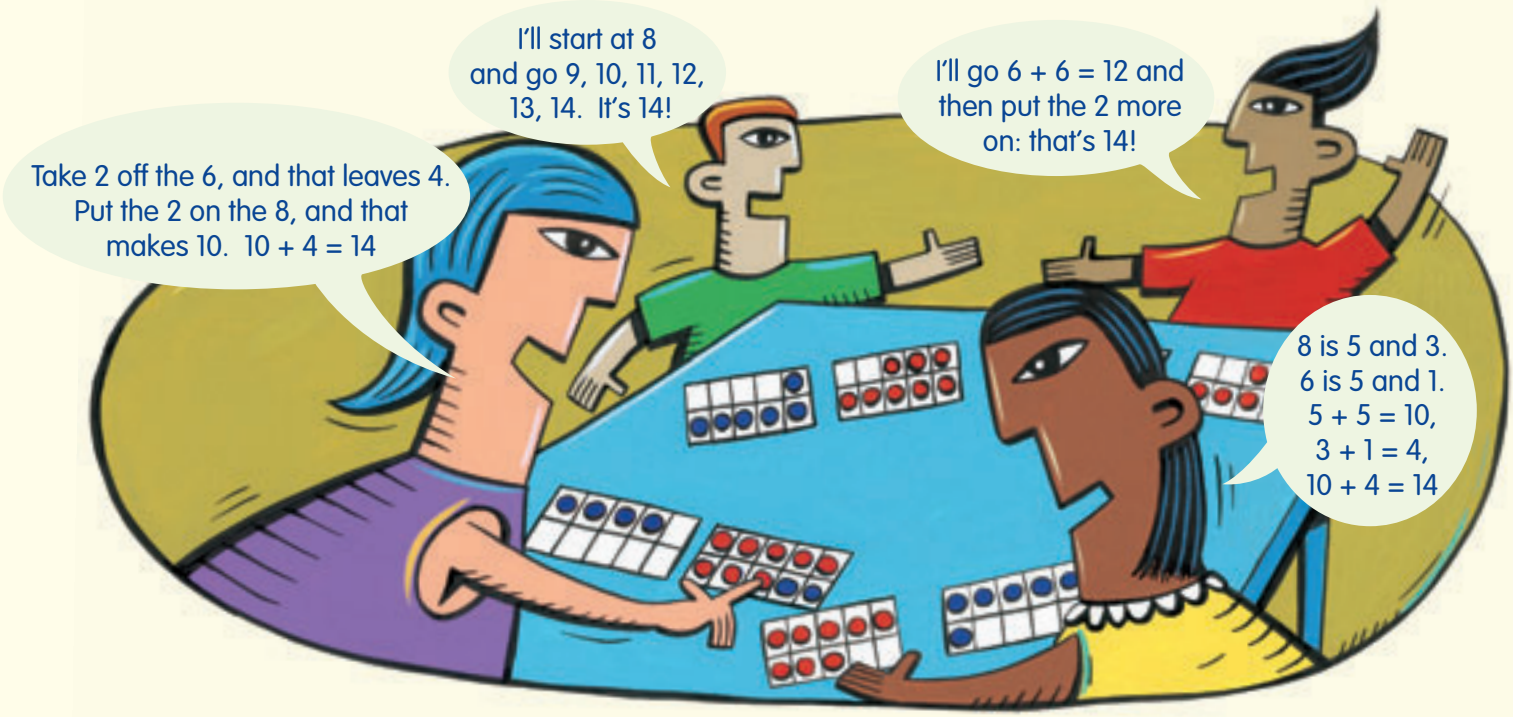

What is 8 and 6 altogether? Here are some different ways of working that out:

1. In your head, use two different ways to work out the answers to these equations. Write down how you worked out each equation in your head.

a. 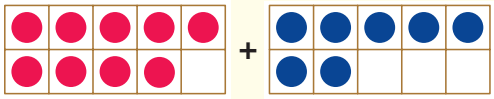

b. 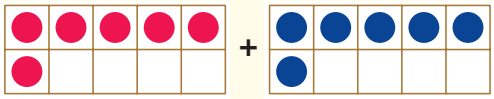

c. 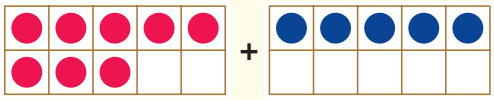

d. 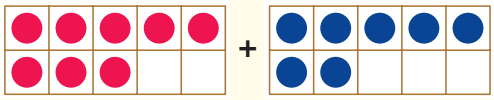

e. 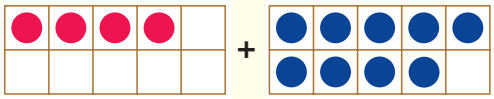

2. Explain to a classmate how you worked it out and which way was easiest for you.