# Domino donuts

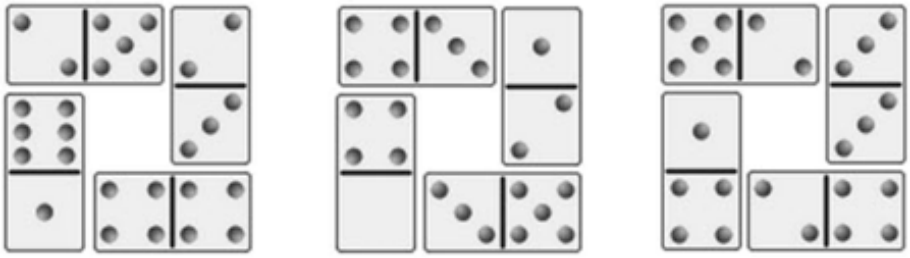

Here are three different domino donuts.

What do you notice about the number of dots on each side of a domino donut?

Find as many different domino donuts as you can with a full set of dominoes.

Is it possible to make a donut with a side total of two?
What is the highest side total that is possible?