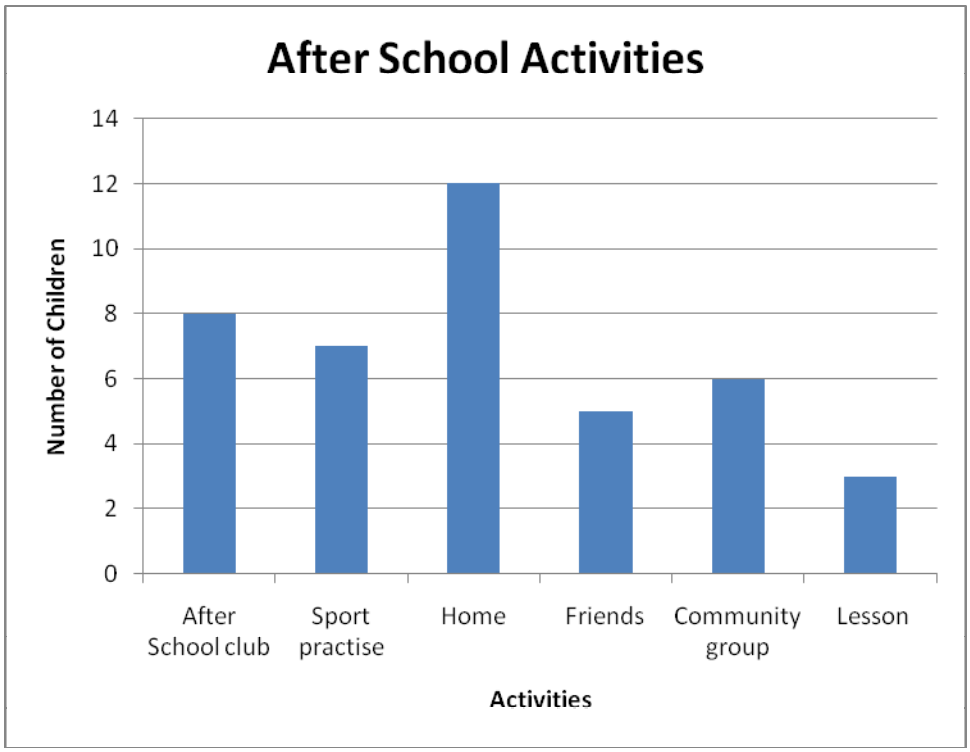

True or False: Copymaster 3

Community groups are groups like Scouts and Kapa Haka
Lesson includes music, art, dance, drama lessons

Tick the statements which you agree with.

1. 8 children went to the After School club.
2. More children go to Sport practise than a Friends house.
3. 2 more children went Home than went After School club.
4. 3 children went to a lesson.
5. Sport practise was the second most popular after school activity.

Write 2 of your own statements about this graph.

1.

2.

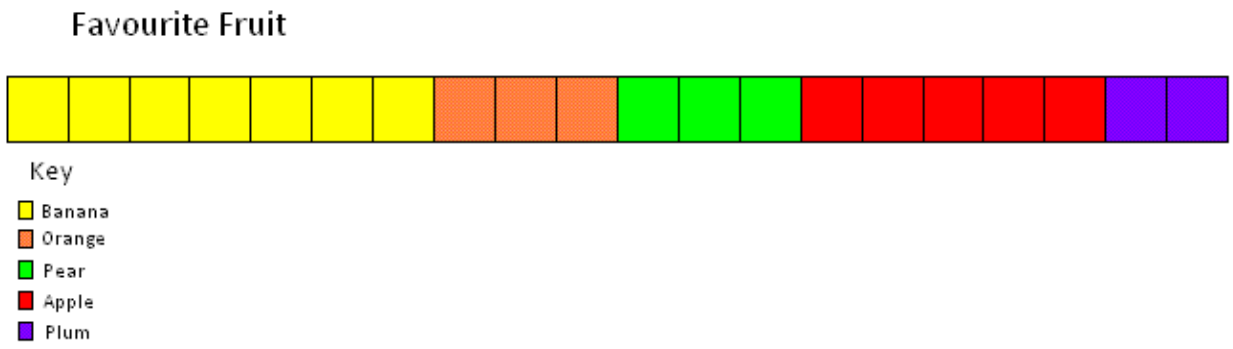

True or False: Copymaster 3

Tick the statements which you agree with.

1. 3 people picked pears.
2. 2 more people picked bananas than picked apples.
3. Plums are more popular than oranges.
4. 4 people picked oranges.
5. Oranges are the second most popular fruit.

Write 2 of your own statements about this graph.

1.

2.

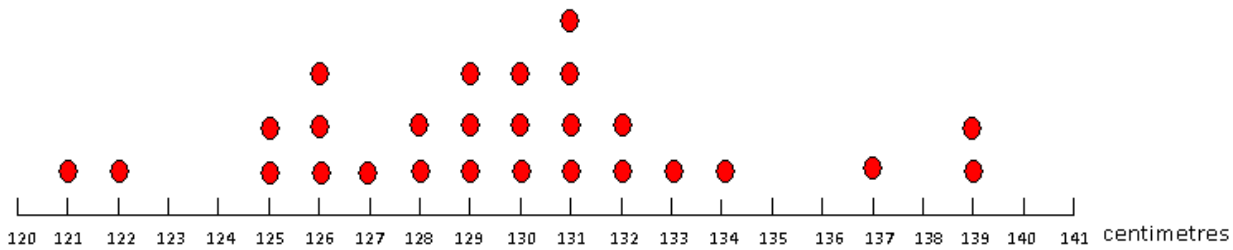

True or False: Copymaster 3

Height of Children in Room 6

Tick the statements which you agree with.

1. 3 people are 126 centimetres tall.
2. The shortest person in Room 6 is 121 centimetres tall.
3. The tallest person is 131 centimetres tall.
4. 127 centimetres is tall in this class.
5. 3 people are over 135 centimetres tall.

Write 2 of your own statements about this graph.

1.

2.