Here are data from several other surveys of orca and dolphin numbers.
Express the fractions for orcas and dolphins in the simplest way you can.

1. Kawhia Harbour

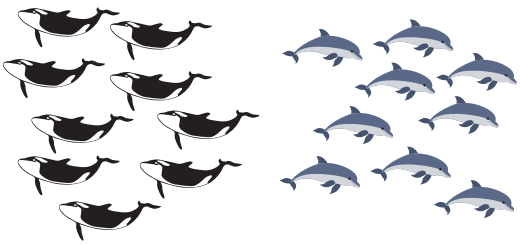		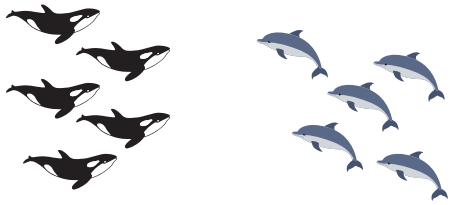	
January		**July**	
Fraction of orcas =		Fraction of orcas =	
Fraction of dolphins =		Fraction of dolphins =	

Is there a change in the fraction for each creature comparing July to January?

2. Whitianga Coast

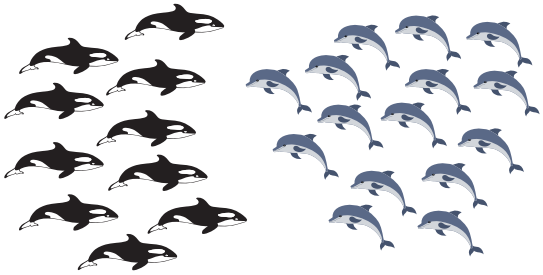		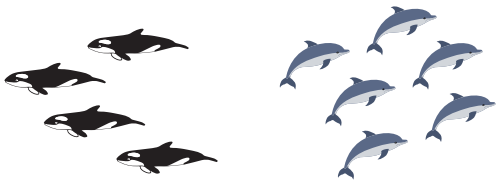	
January		**July**	
Fraction of orcas =		Fraction of orcas =	
Fraction of dolphins =		Fraction of dolphins =	

Is there a change in the fraction for each creature comparing July to January?

3. Queen Charlotte Sound

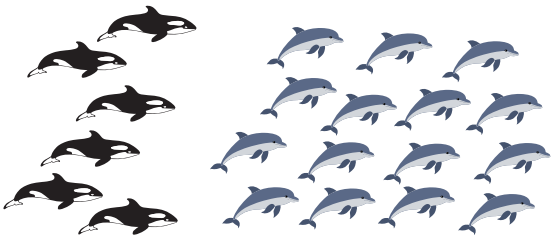		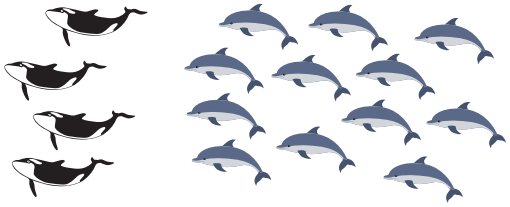	
January		**July**	
Fraction of orcas =		Fraction of orcas =	
Fraction of dolphins =		Fraction of dolphins =	

Is there a change in the fraction for each creature comparing July to January?

4. Kaipara Harbour

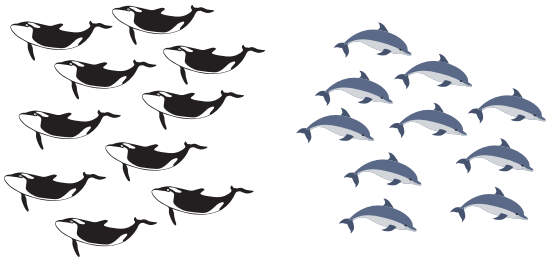		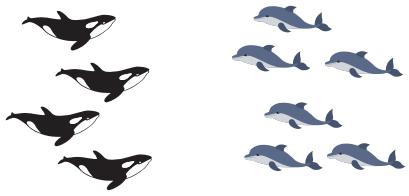	
January		**July**	
Fraction of orcas =		Fraction of orcas =	
Fraction of dolphins =		Fraction of dolphins =	

Is there a change in the fraction for each creature comparing July to January?

5. Akaroa Harbour

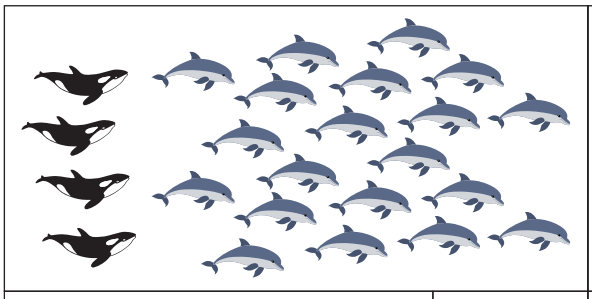		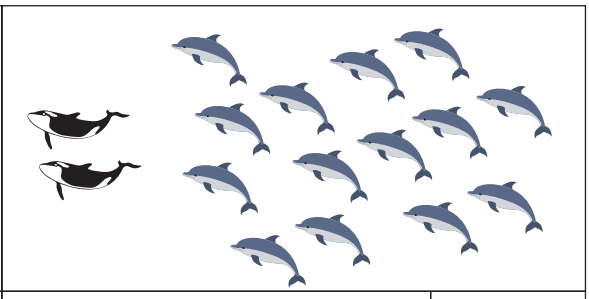	
January		**July**	
Fraction of orcas =		Fraction of orcas =	
Fraction of dolphins =		Fraction of dolphins =	

Is there a change in the fraction for each creature comparing July to January?

6. Hawkes Bay

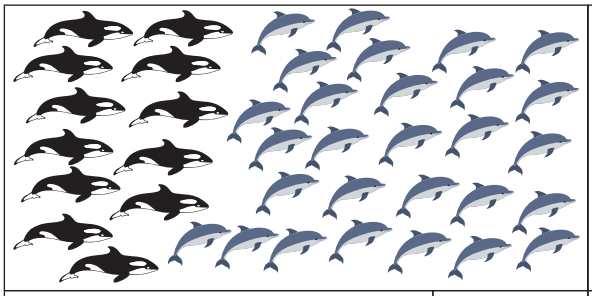		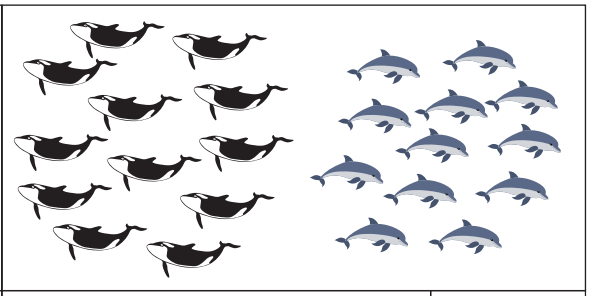	
January		**July**	
Fraction of orcas =		Fraction of orcas =	
Fraction of dolphins =		Fraction of dolphins =	

Is there a change in the fraction for each creature comparing July to January?

7. Make up an orcas and dolphins problem for a classmate to solve.